Mathematical Literacy 4 - Module 1

Name: .....

Marks Available: 50
Time: 45 minutes

Question 1:
Choose the correct answer:

1. If a R900 dress is discounted by 30%, it will cost:
   a. R270
   b. R300
   c. R630
   d. R600

2. On a globe,
   a. The lines of latitude remain equally spaced while the distance between the lines of longitude vary.
   b. The distances remain the same equally spaced for both the lines of latitude and longitude.
   c. The distances between the lines of latitude vary while the distance between the lines of longitude do not vary.
   d. Both the distances between the lines of latitude and longitude vary.

3. A vernier calliper is used to measure:
   a. Weight
   b. Distance
   c. Mass
   d. Volume

4. Velocity is:
   a. the same as speed.
   b. speed in a certain direction.
   c. the gradient / slope of speed.
   d. unrelated to speed.

5. The correct measurement for weight is:
   a. Kilograms
   b. Newtons
   c. kg/m^2
   d. m/s

[10]

Question 2:

Give the meaning of the following terms:

a. Negative numbers:

.....

b. Proportion:

.....

c. Kelvin (K)

.....

d. Pie

.....

e. Improper fraction

.....

[10]

Question 3

Calculate the following:

a. ¾ of ½ of 2400 .....

b. 1600 ÷ 135 (25 – 23) .....

[4]

Question 4

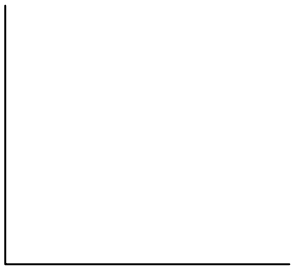

Draw graphs of the following:

a. Zero velocity on distance vs. time (2)

b. Zero velocity on velocity vs. time (2)

c. Constant velocity on distance vs. time (2)

d. Constant velocity on velocity vs. time (2)

e. Constant acceleration on velocity vs. time (2)

[10]

Question 5:

An account with Telkom for ADSL access plus line rental costs R316.27. You work out that you need 10 Gigabytes of data per month.

a. ISP 1 offers prepaid data at R70 / GB. How much would the ten GB of data cost (including line rental)? (4)

b. ISP2 comes in with an offer of R29 / GB with a special on top-ups of R14.50 per GB. Assuming that you buy 2GB on contract and buy the rest of the data as top-ups, how much would this cost you? (4)

_____

_____

_____

c. The special for top-ups end, and for each additional GB, you now have to pay R40. How much more would this cost you than in (b)? (4)

_____

_____

_____

_____

d. Compare the differences in the three prices. (4)

_____

_____

_____

_____

[16]